Name: _____ Date: _____

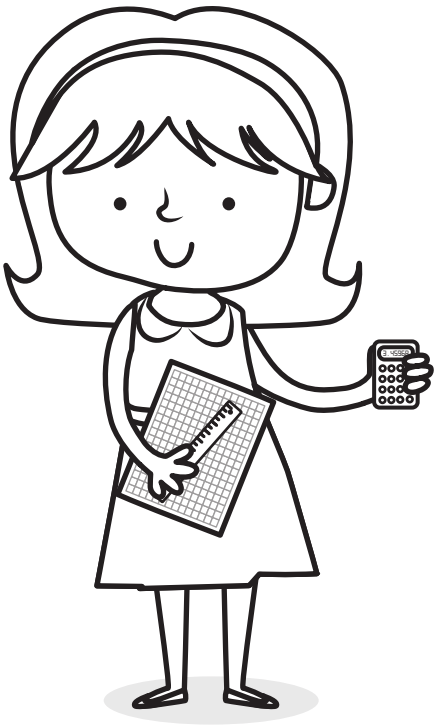

My 2-Digit Place Value - Diary -

TeachStarter

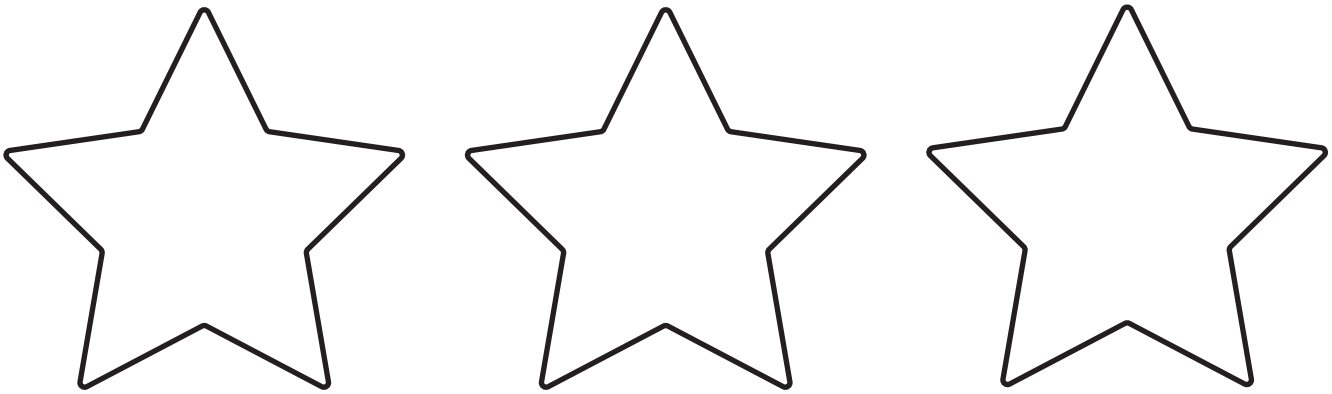

These three numbers are 2-digit numbers!

TeachStarter

I can write my 2-digit numbers in words.

- _____
- _____
- _____

TeachStarter

I can sequence my 2-digit numbers from smallest to largest.

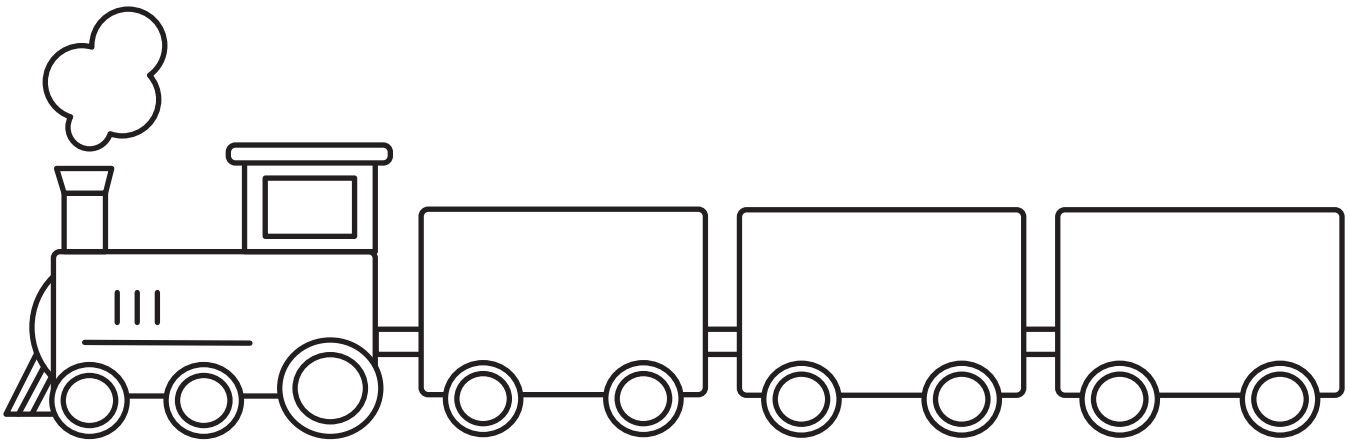

TeachStarter

I can find a picture of my 2-digit numbers.

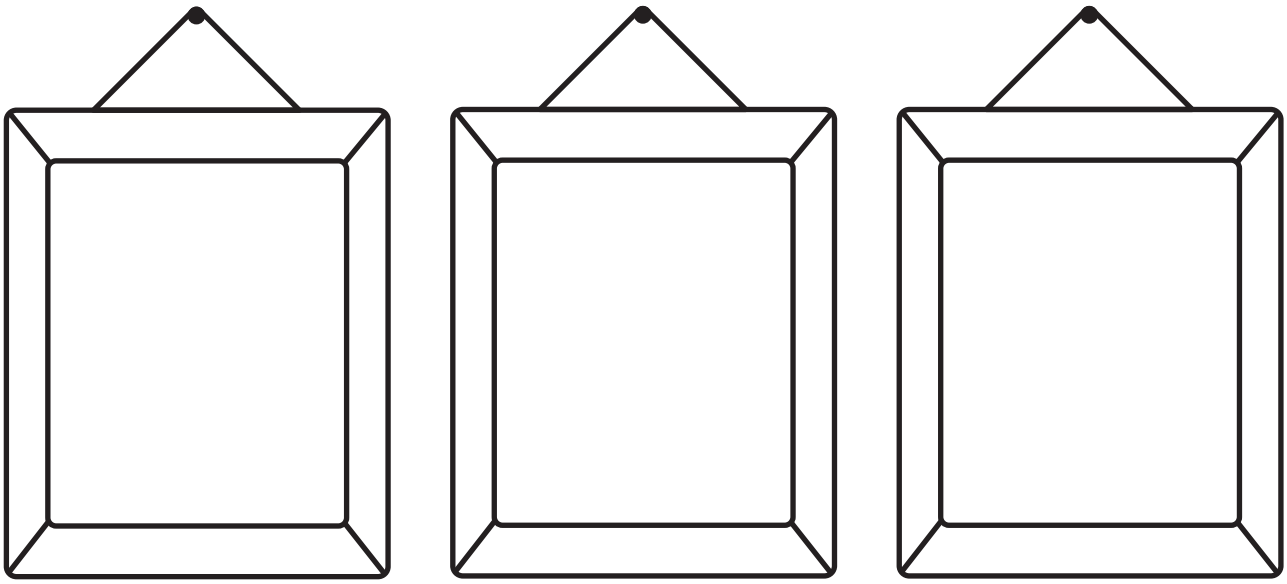

TeachStarter

I can create a skip pattern starting at each of my 2-digit numbers.

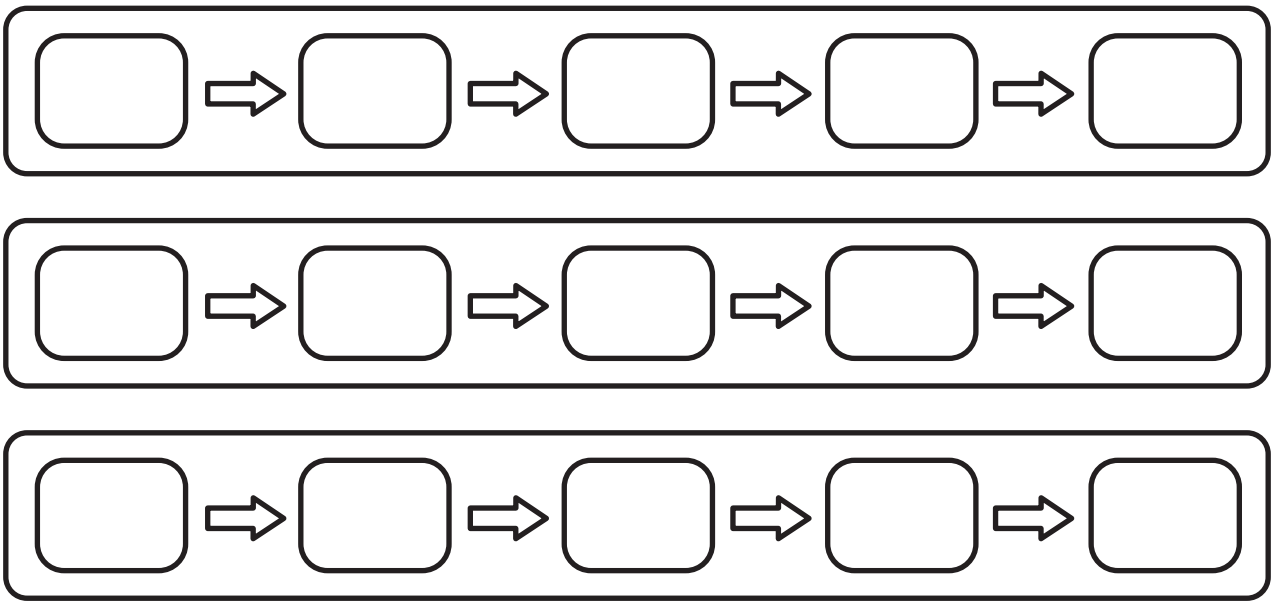

TeachStarter

I can place my 2-digit numbers on a number line.

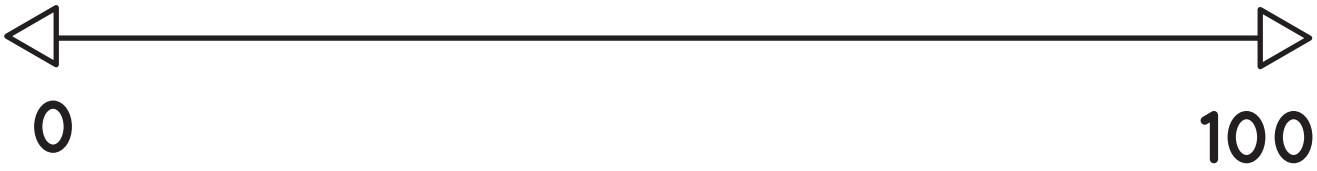

TeachStarter

I know how many tens and ones are in each of my 2-digit numbers.

tens	ones

tens	ones

tens	ones

TeachStarter

I can expand each of my 2-digit numbers.

	=		+	
	=		+	
	=		+	

TeachStarter

I can make each of my 2-digit numbers with MAB.

tens	ones

tens	ones

tens	ones

TeachStarter

TeachStarter

TeachStarter